Grade 3+: Number Sense

Names: _____ Date: _____

Collaborative Task

1. A student is asked how many tens are in the number 412.

   Do you think that there is more than one answer?

   Draw a picture to show your thinking?

2. How are the sevens in 737 different?

Grade 3+: Number Sense Student Response

Name: _____ Date:_____

Assessment Question:	**Reflections**
1. Write the number your teacher says. Here is an example: If your teacher says one hundred nineteen, you write 119. A. _____ B. _____ C. _____ D. _____	
2. What number is shown by the blocks? _____ 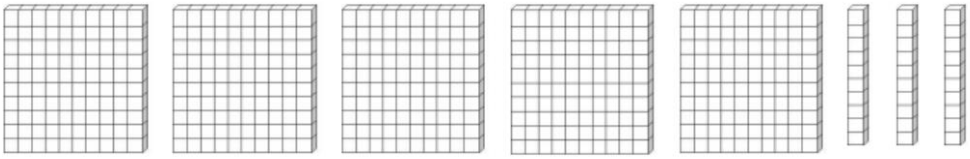	
3. What number is shown by the dots below? 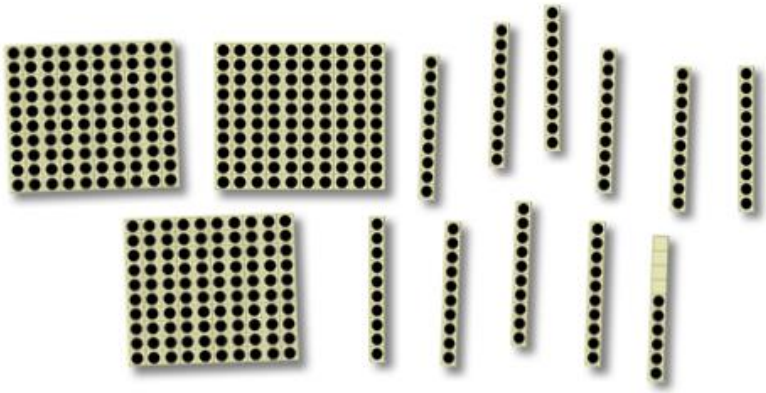	

4.

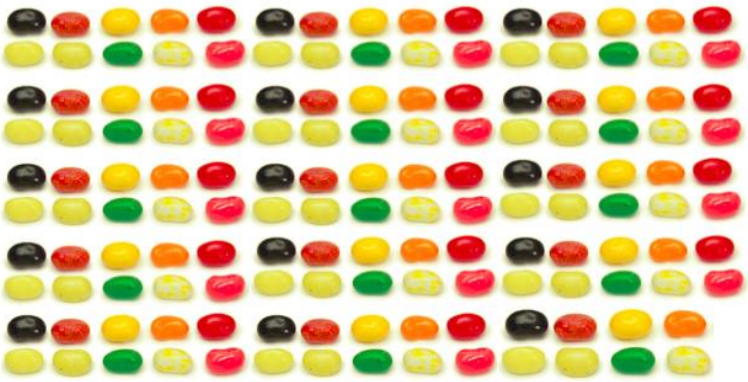

What is the value of the underlined digit?

   Circle the quantity that it represents in the picture below.

1<u>4</u>8 jelly beans

5. Order these numbers from least to greatest…

605, 714, 711, 709

_____, _____, _____, _____

6. One way to break apart the number 415 is to write it as 4 hundreds and 15 ones. Show two more ways to break apart 415.

Grade 3+: Number Sense

Name:_____ Date: _____

Performance Task:

- Choose a number from the following: 24, 18, 36, 144, 45, 15
- Write your chosen number inside the centre box.
- Represent the number in pictures, numbers, and words in the surrounding boxes.

Grade 3+: Number Sense

Name: _____ Date: _____

Performance Task:

<table>
<tr><td> 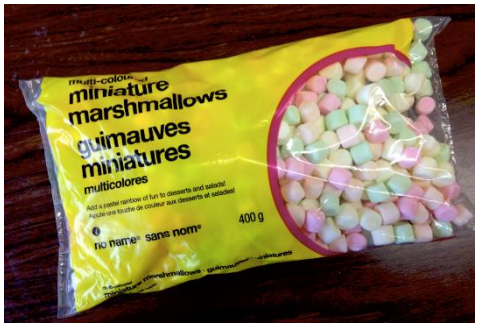

This is a 400g bag of mini marshmallows</td><td rowspan="3">What is a reasonable but too low estimate for the number of marshmallows ? _____

What is a reasonable but too high estimate for the number of marshmallows ? _____

Using pictures, numbers and words, show how many mini marshmallows are in the full bag</td></tr>
<tr><td> 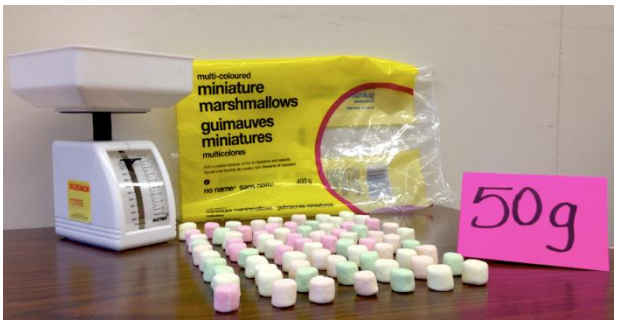

75 mini marshmallows = 50 g</td></tr>
<tr><td> 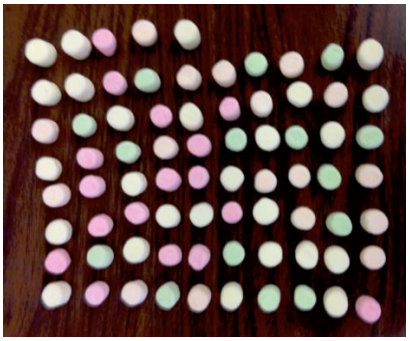 </td></tr>
</table>